Name_____ Date_____

Geometry – Surface Area of Prisms

Find the surface area of each prism.

1)

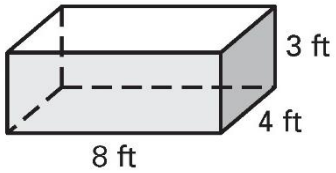

2)

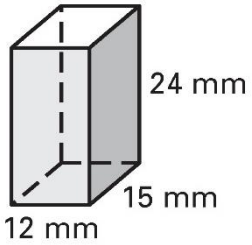

3)

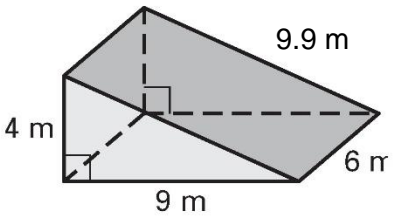

4)

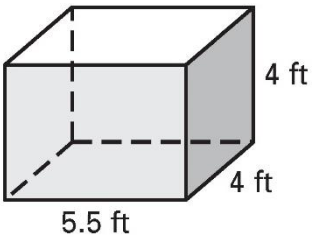

5)

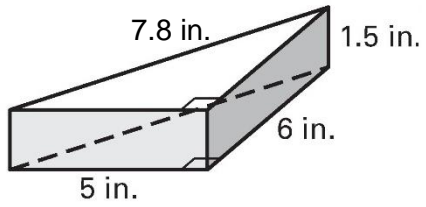

6)

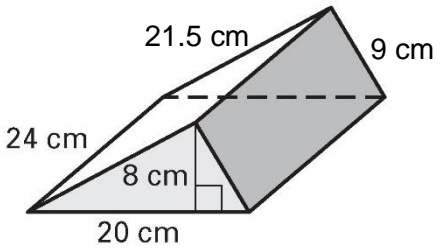

Make a sketch of the rectangular prism with the given dimensions. Then find its surface area.

7) length = 2 in., width = 2 in., height = 3 in.

8) length = 5 cm, width = 6 cm, height = 7 cm

9)

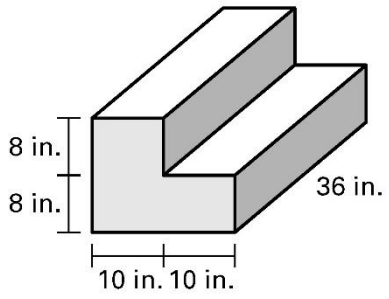

Find the surface area of the figure.